Quarters

If you split a shape into equal pieces,

each piece is called a **quarter**.

This shows a **circle** divided into quarters.

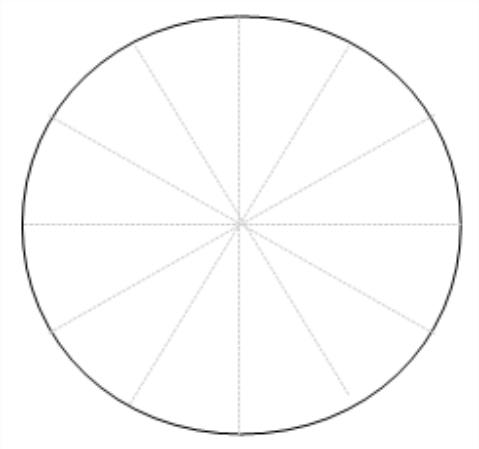

This shows a **rectangle** split into quarters.

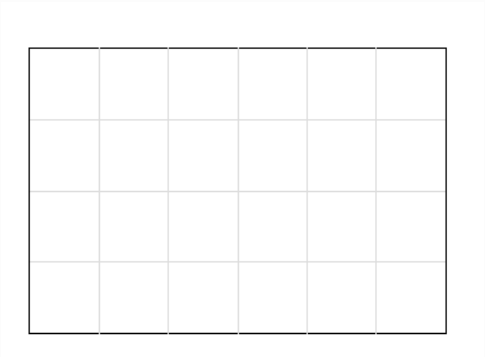

One quarter of this rectangle is **shaded**.

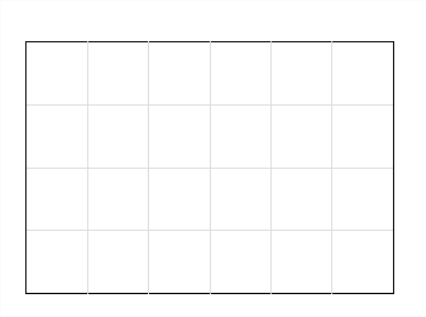

You **write** this as $\frac{\quad}{\quad}$.

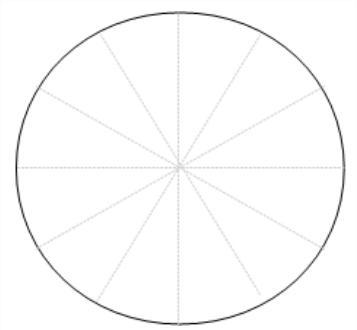

Three quarters of this circle are **shaded**.

You **write** this as $\frac{\quad}{\quad}$.